Q.1

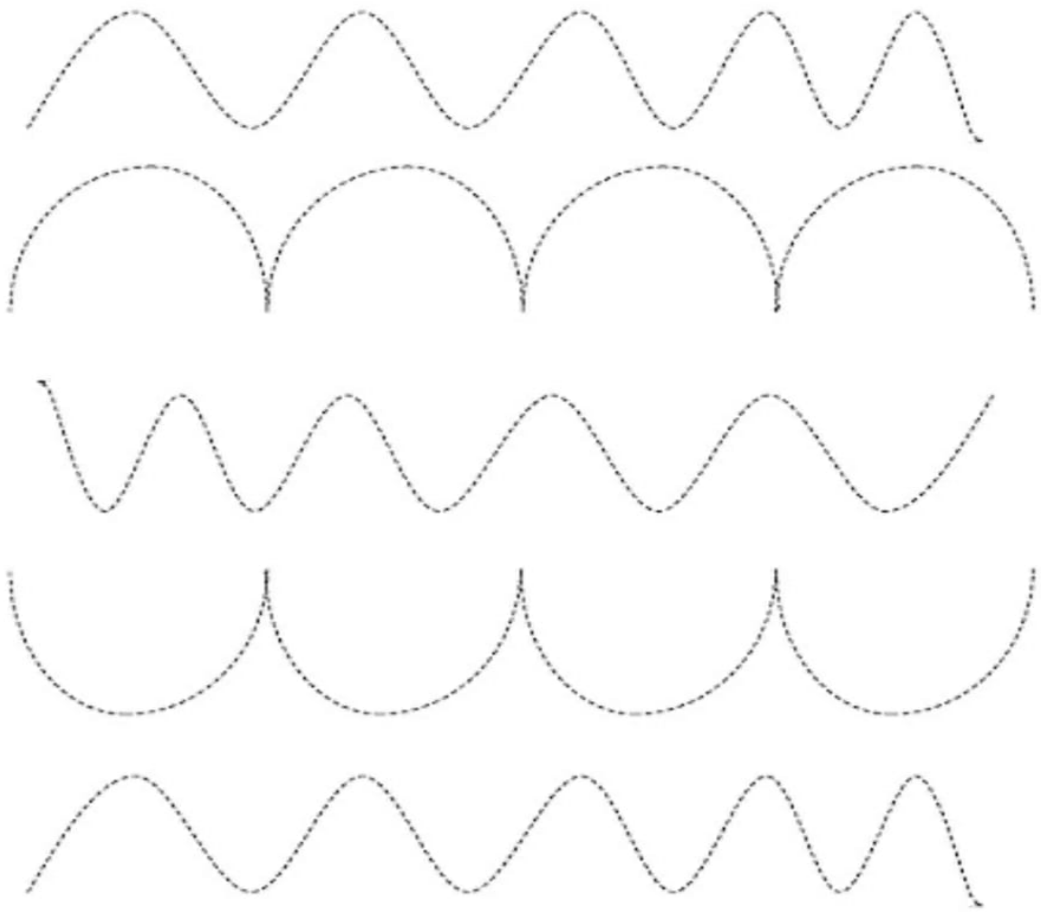

TRACE THE CURVES (MARKS 3)

Q.2 TRACES THE FOLLOWING CURVES. (MARKS 3)

(i)

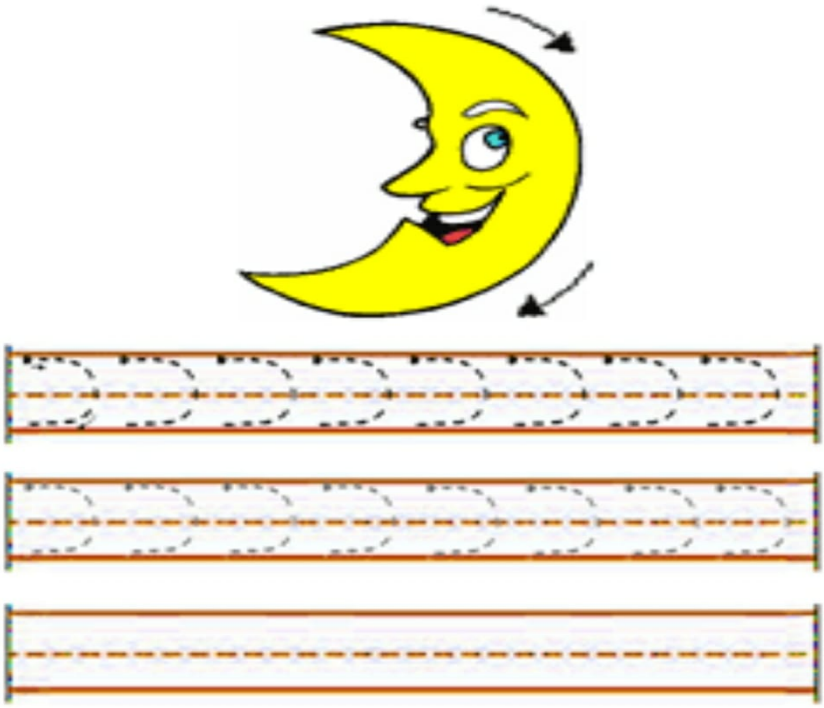

TRACES THE CURVES FROM TOP TO BOTTOM. (MARKS 1 ½)

(ii)

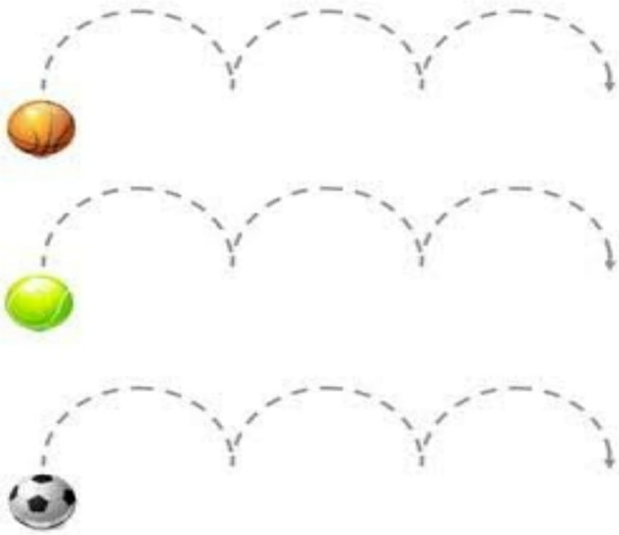

TRACE THE UP CURVES (MARKS 1 ½)

Q. 3

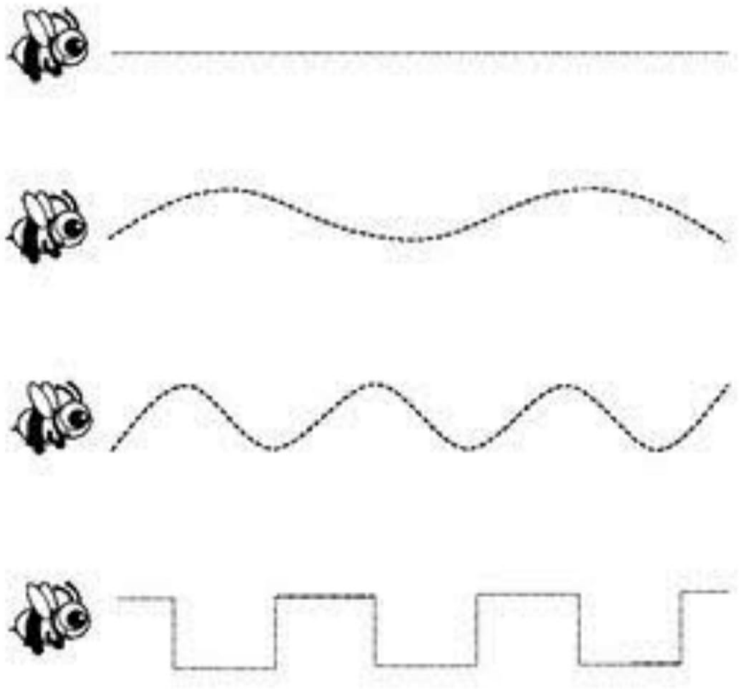

TRACE THE LINES AND CURVES. **(MARKS 2)**

Q. 4

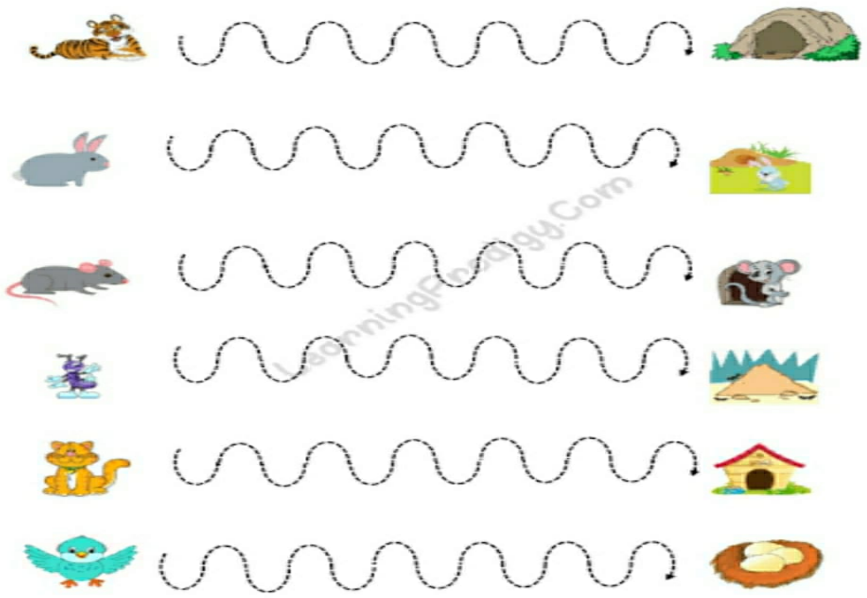

TRACE THE LINES AND CURVES. **(MARKS 2)**